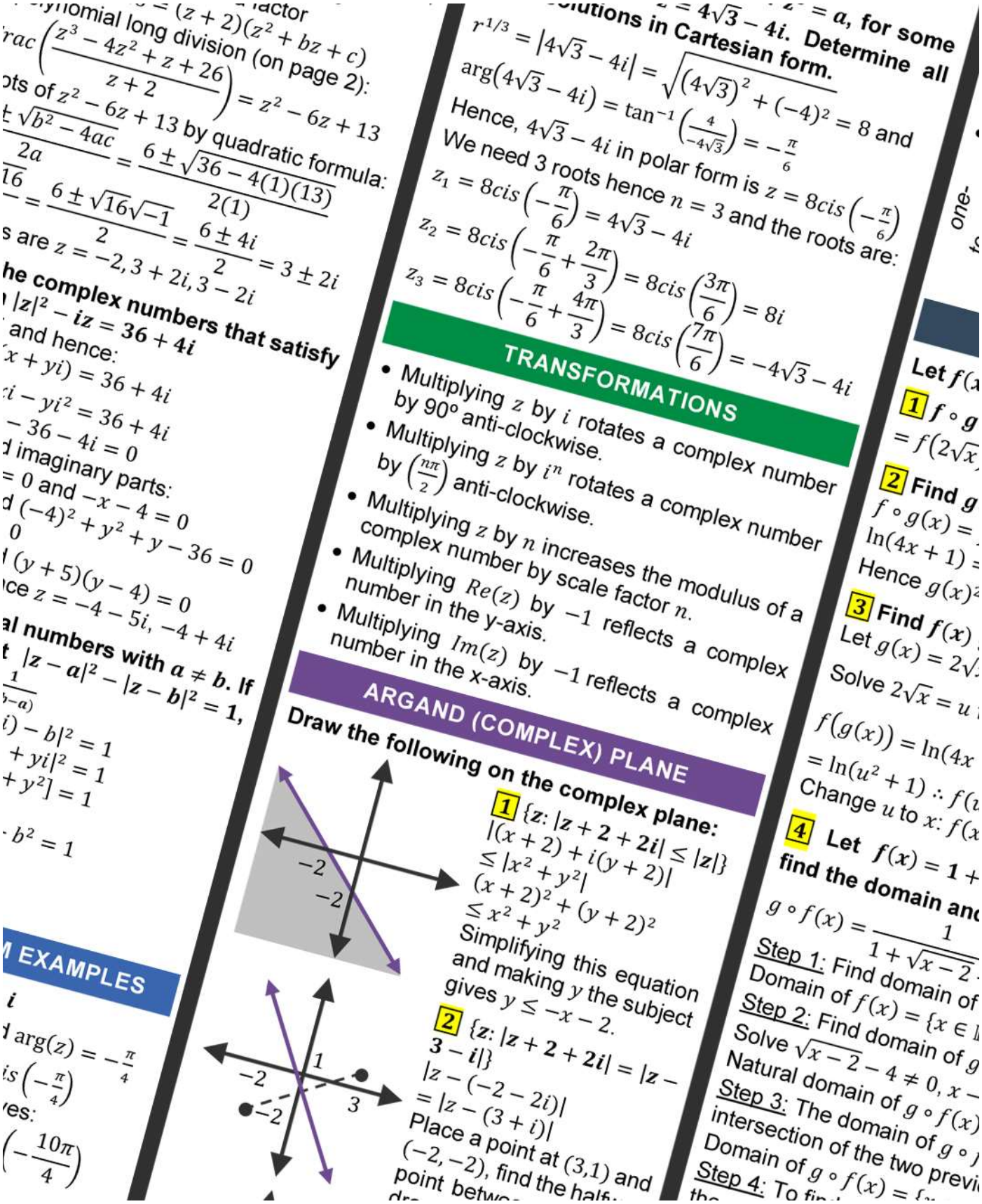

ATAR Mathematics Specialist Units 3 & 4

Exam Notes for WA Year 12 Students

Created by Anthony Bochrinis
Version 1.4 (22/09/17)

Sharpened®

Year 12 ATAR Mathematics Specialist Units 3 & 4 Exam Notes

Exam Notes License Information

These exam notes are an attribution, non-commercial, no-derivative work protected by Creative Commons 3.0 Australia. This means that you are free to share, copy and redistribute these exam notes in any medium or format under the following three conditions:

Attribution
You must give appropriate credit and provide a link to our website (www.sharpened.com.au) whenever you refer to these exam notes.

Non-Commercial
You are strictly not allowed to use these exam notes for any commercial purposes under any circumstances.

No Derivatives
If you change, edit or alter the original state of these exam notes, you are not allowed to distribute or shared the modified material under any circumstances.

About the Creator – Anthony Bochrinis

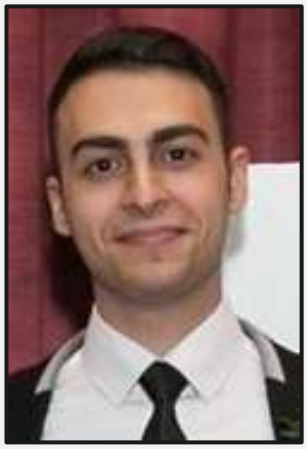

I graduated from high school in 2012, completed a Bachelor of Actuarial Science in 2015 and am currently completing my Graduate Diploma in Secondary Education with the goal of becoming a full-time high school teacher next year!

My original exam notes (created in 2013) were inspired by Severus Snape's copy of Advanced Potion Making in Harry Potter and the Half-Blood Prince; a textbook filled with annotations containing all of the pro tips and secrets to help gain a clearer understanding.

I hope that my exam notes help to sharpen your knowledge and I wish you all the best in your exams!

Using these Exam Notes

These exam notes are designed to be a complement to your studies throughout the year. As such, I recommend using these exam notes during class, during tests, whilst studying at home or in the library and even in the calculator-assumed section of your mock and WACE exams.

These exam notes contain theory, diagrams, formulae and worked examples based off the official SCSA syllabus to give you a full revision of the entire course in just 4 pages. For more detailed information about our most frequently asked questions about the use of these exam notes, please visit my website or email me.

Website: www.sharpened.com.au
E-Mail Address: support@sharpened.com.au

... without further ado, I present my exam notes!

COMPLEX NUMBERS

IMAGINARY NUMBERS

$i^{-4}=1$	$i^0=1$	$i^4=1$
$i^{-3}=\sqrt{-1}$	$i^1=\sqrt{-1}$	$i^5=\sqrt{-1}$
$i^{-2}=-1$	$i^2=-1$	$i^6=-1$
$i^{-1}=-i$	$i^3=-i$	$i^7=-i$

COMPLEX NUMBER NOTATION

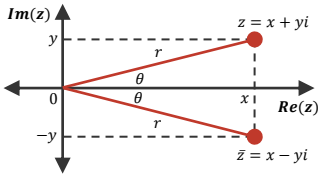

- Im: imaginary axis (vertical axis)
- Re: real axis (horizontal axis)
- z: complex number ($z=x+yi$)
- $\bar{z}$: conjugate of a complex number ($\bar{z}=x-yi$) and is reflected in the real axis
- x: real components (horizontal axis)
- y: imaginary component (vertical axis)
- r: modulus (length) of a complex number and can also be represented by $|z|$
- θ: argument (angle that the complex number makes with the real axis) of a complex number and can also be represented by $\arg(z)$

RECTANGULAR (CARTESIAN) FORM

- $z=x+yi$ where:
  - x: is the real component
  - y: is the imaginary component

Convert Polar to Rectangular (Cartesian):
- $x=r\times\cos(\theta)$ and $y=r\times\sin(\theta)$

Distance between two points A and B:
- $\overrightarrow{AB}=\sqrt{(x_B^2-x_A^2)^2+(y_B^2-y_A^2)^2}$

POLAR FORM

- $z=r\times cis(\theta)$ where:
  - r: is the modulus
  - θ: is the argument
  - $cis(\theta)$: is short for $\cos(\theta)+isin(\theta)$

Convert Rectangular (Cartesian) to Polar:
- $r=|z|=\sqrt{x^2+y^2}$ and $\theta=\tan^{-1}\left(\frac{y}{x}\right)$

Distance between two points A and B:
- $\overrightarrow{AB}=\sqrt{r_A^2+r_B^2-2r_Ar_B\cos(\theta_A-\theta_B)}$

COMPLEX NUMBER RULES

Rules for Complex Conjugates

$\overline{z_1\pm z_2}=\overline{z_1}\pm\overline{z_2}$	$\overline{z_1\times z_2}=\overline{z_1}\times\overline{z_2}$
$\bar{z}=x-yi=rcis(-\theta)$	
$z+\bar{z}=2Re(z)=2x=2rcos\theta$	
$z-\bar{z}=2iIm(z)=2yi=2r(i\sin\theta)$	
$z\times\bar{z}=x^2+y^2=\lvert z\rvert^2=r^2$	
$\frac{z}{\bar{z}}=\left(\frac{x^2-y^2}{x^2+y^2}\right)+i\left(\frac{2xy}{x^2+y^2}\right)=cis(2\theta)$	

Rules for Arguments

$\arg(z\times w)=\arg(z)+\arg(w)$
$\arg(z\div w)=\arg(z)-\arg(w)$

Rules for Moduli

$\lvert z\times w\rvert=\lvert z\rvert\times\lvert w\rvert$	$\left\lvert\frac{z}{w}\right\rvert=\frac{\lvert z\rvert}{\lvert w\rvert}$

More Complex Number Rules

$z^{-1}=\frac{1}{z}=\frac{1}{x+yi}\times\frac{x-yi}{x-yi}=\frac{x-yi}{x^2+y^2}=\frac{\bar{z}}{\lvert z\rvert}$
$\frac{z}{w}=\frac{a+bi}{c+di}=\frac{a+bi}{c+di}\times\frac{c-di}{c-di}=\frac{z\times\bar{w}}{\lvert w\rvert^2}$

DE MOIVRE'S THEOREM

- $(rcis\,\theta)^n=r^n\cos(n\theta)+r^nisin(n\theta)$
- $z^n=|z|^ncis(n\theta)$
- $z^{\frac{1}{n}}=|z|^{1/n}\left[cis\left(\frac{\theta+2\pi k}{n}\right)\right]$ for an integer k
- Find the complex n^{th} roots of a non-zero complex number z:
  - Step 1: Write z in polar form: $z=r(cis\theta)$
  - Step 2: z will have n different n^{th} roots (i.e. 3 cube roots, 4 fourth roots etc.)
  - Step 3: All these roots will have the same modulus $|z|^{1/n}=r^{1/n}$
  - Step 4: Roots have different arguments: $\frac{\theta}{n},\frac{\theta+(1\times2\pi)}{n},\frac{\theta+(2\times2\pi)}{n},\ldots,\frac{\theta+((n-1)\times2\pi)}{n}$
  - Step 5: The complex n^{th} roots of z are given in polar form by:
    - $z_1=r^{1/n}cis\left(\frac{\theta}{n}\right)$
    - $z_2=r^{1/n}cis\left(\frac{\theta+(1\times2\pi)}{n}\right)$
    - $z_3=r^{1/n}cis\left(\frac{\theta+(2\times2\pi)}{n}\right)$ and so on…
    - $z_n=r^{1/n}cis\left(\frac{\theta+((n-1)\times2\pi)}{n}\right)$

COMPLEX NUMBER EXAMPLES

1 Express $\frac{4+3i}{2-i}$ in cartesian form.

$\frac{4+3i}{2-i}=\frac{4+3i}{2-i}\times\frac{2+i}{2+i}=\frac{(4+3i)(2+i)}{(2-i)(2+i)}$
$=\frac{8+4i+6i+3i^2}{4-i^2}=\frac{5+10i}{5}=1+2i$

2 Express $(-\sqrt{3}+i)(4+4i)$ in polar form.

Converting $(-\sqrt{3}+i)$ to polar form:
$r=|z|=\sqrt{(-\sqrt{3})^2+1^2}=\sqrt{4}=2$
$\theta=\arg(z)=tan^{-1}\left(\frac{1}{-\sqrt{3}}\right)=-\frac{\pi}{6}$ but as z is in the second quadrant, $\arg(z)=-\frac{\pi}{6}+\pi=\frac{5\pi}{6}$
Converting $(4+4i)$ to polar form:
$r=|z|=\sqrt{4^2+4^2}=\sqrt{32}=\sqrt{16}\sqrt{2}=4\sqrt{2}$
$\theta=\arg(z)=tan^{-1}\left(\frac{4}{4}\right)=\frac{\pi}{4}$
Multiplying two complex numbers together:
$\left[2cis\left(\frac{5\pi}{6}\right)\right]\times\left[4\sqrt{2}cis\left(\frac{\pi}{4}\right)\right]=8\sqrt{2}cis\left(\frac{5\pi}{6}+\frac{\pi}{4}\right)$
$=8\sqrt{2}cis\left(\frac{26\pi}{24}\right)=8\sqrt{2}cis\left(\frac{13\pi}{12}\right)$

3 Determine all roots, real and complex, of the equation $f(z)=z^3-4z^2+z+26$

Substitute different values of z until $f(z)=0$:
$f(0)=26\neq0$, $f(1)=24\neq0$, $f(-1)=20\neq0$, $f(2)=20\neq0\rightarrow$ these are not factors
$f(-2)=0$ hence $(z+2)$ is a factor
$\therefore z^3-4z^2+z+26=(z+2)(z^2+bz+c)$
Using polynomial long division (on page 2):
$propFrac\left(\frac{z^3-4z^2+z+26}{z+2}\right)=z^2-6z+13$
Find roots of $z^2-6z+13$ by quadratic formula:
$z=\frac{-b\pm\sqrt{b^2-4ac}}{2a}=\frac{6\pm\sqrt{36-4(1)(13)}}{2(1)}$
$=\frac{6\pm\sqrt{-16}}{2}=\frac{6\pm\sqrt{16}\sqrt{-1}}{2}=\frac{6\pm4i}{2}=3\pm2i$
Hence roots are $z=-2,3+2i,3-2i$

4 Find all the complex numbers that satisfy the equation $|z|^2-iz=36+4i$

Let $z=x+yi$ and hence:
$|(x+yi)|^2-i(x+yi)=36+4i$
$\left(\sqrt{x^2+y^2}\right)^2-xi-yi^2=36+4i$
$x^2+y^2-xi+y-36-4i=0$
Equating real and imaginary parts:
$x^2+y^2+y-36=0$ and $-x-4=0$
Hence, $x=-4$ and $(-4)^2+y^2+y-36=0$
$16+y^2+y-36=0$
$y^2+y-20=0$ and $(y+5)(y-4)=0$
Giving $y=-5,4$ hence $z=-4-5i,-4+4i$

5 Let a and b be real numbers with $a\neq b$. If $z=x+yi$ such that $|z-a|^2-|z-b|^2=1$, prove that $x=\frac{a+b}{2}+\frac{1}{2(b-a)}$

$|(x+yi)-a|^2-|(x+yi)-b|^2=1$
$|(x-a)+yi|^2-|(x-b)+yi|^2=1$
$(x-a)^2+y^2-[(x-b)^2+y^2]=1$
$(x-a)^2-(x-b)^2=1$
$x^2-2ax+a^2-x^2+2bx-b^2=1$
$(2b-2a)x+a^2-b^2=1$
$x=\frac{1-a^2+b^2}{2b-2a}=\frac{a+b}{2}+\frac{1}{2(b-a)}$

DE MOIVRE'S THEOREM EXAMPLES

1 Find z^{10} given that $z=1-i$

$r=|z|=\sqrt{1^2+(-1)^2}=\sqrt{2}$ and $\arg(z)=-\frac{\pi}{4}$
Hence, z in polar form is $z=\sqrt{2}cis\left(-\frac{\pi}{4}\right)$
Applying De Moivre's Theorem gives:
$z^{10}=\left(\sqrt{2}\right)^{10}cis\left(10\times-\frac{\pi}{4}\right)=2^5cis\left(-\frac{10\pi}{4}\right)$
$=32cis\left(-\frac{5\pi}{2}\right)=32cis\left(-\frac{5\pi}{2}+2\pi\right)$
$=32cis\left(-\frac{\pi}{2}\right)=32\left[cos\left(-\frac{\pi}{2}\right)+i\,sin\left(-\frac{\pi}{2}\right)\right]$
$=32[0+i(-1)]=-32i$

2 Use De Moivre's Theorem to find the smallest positive angle θ for which: $(cos\theta+i\,sin\theta)^{15}=-i$

$\cos(15\theta)+i\,sin(15\theta)=0-i$
Equating real and imaginary parts:
$0=\cos(15\theta)$ and $-1=sin(15\theta)$
Considering both conditions, $15\theta=\frac{3\pi}{2}$
Hence, $\theta=\frac{3\pi}{30}=\frac{\pi}{10}$ is the smallest positive angle

3 By expanding $(cos\theta+i\,sin\theta)^3$ show that $cos^3\theta=\frac{1}{4}cos3\theta+\frac{3}{4}cos\theta$

Step 1: expand the brackets of $(cos\theta+i\,sin\theta)^3$:
$(cos\theta+i\,sin\theta)^3=\cos^3\theta+3\cos^2\theta(i\,sin\theta)+3\cos(i\,sin\theta)^2+(i\,sin\theta)^3$
$=\cos^3\theta+3icos^2\theta sin\theta-3cos\theta\sin^2\theta-i\sin^3\theta$
Step 2: simplify $(cos\theta+i\,sin\theta)^3$ using De Moivre's Theorem:
$(cos\theta+i\,sin\theta)^3=cos3\theta+i\,sin3\theta$
Step 3: equating the real parts:
$\cos^3\theta-3cos\theta\sin^2\theta=cos3\theta$
$\cos^3\theta=cos3\theta+3cos\theta(1-\cos^2\theta)$
$\cos^3\theta=cos3\theta+3cos\theta-3\cos^3\theta$
$4\cos^3\theta=cos3\theta+3cos\theta$
$\cos^3\theta=\frac{1}{4}cos3\theta+\frac{3}{4}cos\theta$

DE MOIVRE'S THEOREM EXAMPLES

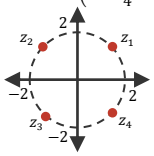

4 Find and graph all the complex fourth roots of -16 on an argand plane.

$r=|-16|=\sqrt{(-16)^2}=16$ and $\arg(-16)=\pi$
Hence, -16 in polar form is $z=16cis(\pi)$
We need 4 roots hence $n=4$ and the roots are:
$z_1=16^{\frac{1}{4}}cis\left(\frac{\pi}{4}\right)=2cis\left(\frac{\pi}{4}\right)$
$z_2=16^{\frac{1}{4}}cis\left(\frac{\pi+(1\times2\pi)}{4}\right)=2cis\left(\frac{3\pi}{4}\right)$
$z_3=16^{\frac{1}{4}}cis\left(\frac{\pi+(2\times2\pi)}{4}\right)=2cis\left(\frac{5\pi}{4}\right)$
$z_4=16^{\frac{1}{4}}cis\left(\frac{\pi+(3\times2\pi)}{4}\right)=2cis\left(\frac{7\pi}{4}\right)$

Note that there are $n=4$ roots and that all roots are equally spaced out by an angle of $\frac{2\pi}{n}=\frac{2\pi}{4}=\frac{\pi}{2}$

5 One of the solutions of $z^3=a$, for some constant a, is $z=4\sqrt{3}-4i$. Determine all other solutions in Cartesian form.

$r^{1/3}=\left|4\sqrt{3}-4i\right|=\sqrt{\left(4\sqrt{3}\right)^2+(-4)^2}=8$ and
$\arg\left(4\sqrt{3}-4i\right)=\tan^{-1}\left(\frac{4}{-4\sqrt{3}}\right)=-\frac{\pi}{6}$
Hence, $4\sqrt{3}-4i$ in polar form is $z=8cis\left(-\frac{\pi}{6}\right)$
We need 3 roots hence $n=3$ and the roots are:
$z_1=8cis\left(-\frac{\pi}{6}\right)=4\sqrt{3}-4i$
$z_2=8cis\left(-\frac{\pi}{6}+\frac{2\pi}{3}\right)=8cis\left(\frac{3\pi}{6}\right)=8i$
$z_3=8cis\left(-\frac{\pi}{6}+\frac{4\pi}{3}\right)=8cis\left(\frac{7\pi}{6}\right)=-4\sqrt{3}-4i$

TRANSFORMATIONS

- Multiplying z by i rotates a complex number by 90º anti-clockwise.
- Multiplying z by i^n rotates a complex number by $\left(\frac{n\pi}{2}\right)$ anti-clockwise.
- Multiplying z by n increases the modulus of a complex number by scale factor n.
- Multiplying $Re(z)$ by -1 reflects a complex number in the y-axis.
- Multiplying $Im(z)$ by -1 reflects a complex number in the x-axis.

ARGAND (COMPLEX) PLANE

Draw the following on the complex plane:

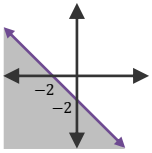

1

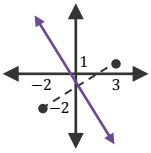

$\{z:|z+2+2i|\leq|z|\}$
$|(x+2)+i(y+2)|$
$\leq|x^2+y^2|$
$(x+2)^2+(y+2)^2$
$\leq x^2+y^2$
Simplifying this equation and making y the subject gives $y\leq-x-2$.

2

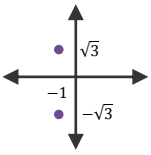

$\{z:|z+2+2i|=|z-3-i|\}$
$|z-(-2-2i)|$
$=|z-(3+i)|$
Place a point at (3,1) and (−2,−2), find the halfway point between them and draw a perpendicular.

3

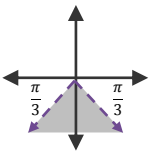

$\{z:z^2=-2z-4\}$
$z^2+2z+4=0$
Use quadratic equation to solve for z:
$z=-1\pm\sqrt{3}i$
$\therefore z=-1+\sqrt{3}i$ and
$z=-1-\sqrt{3}i$

4

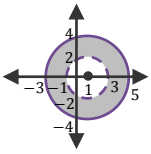

$\left\{z:-\frac{\pi}{3}<arg(iz)<\frac{\pi}{3}\right\}$
$iz=i\times(x+yi)$
$xi+yi^2=xi-y$
$\therefore$ iz rotates a complex number by 90º anti-clockwise. Needs to be reversed in the answer.

5

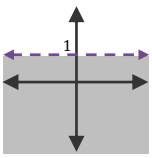

$\{z:2<|z-1|\leq4\}$
Draw a point at (1,0) and draw a doughnut with outer radius of 4 and inner radius of 2. Always take note of the inequality symbols used in the equation.

6 $\{z:z-\bar{z}<2i\}$
$(x+yi)-(x-yi)<2i$
$x+yi-x+yi<2i$
$2yi<2i$
$yi<i$
$y<1$
Take note of the inequality symbol used.

FUNCTIONS

DEFINITION OF A FUNCTION

A function is one that:
- Passes the vertical line test

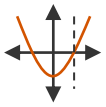

Vertical line cuts the curve once, so it passes the vertical line test. Therefore, this is a function.

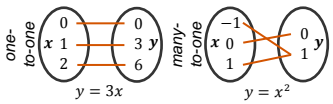

- Is *one-to-one* or *many-to-one*

DEFINITION OF A NON - FUNCTION

A non-function (a.k.a. relation) is one that:
- Fails the vertical line test

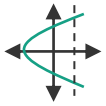

Vertical line cuts the curve twice, so it fails the vertical line test. Therefore, this is not a function.

- Is *one-to-many*

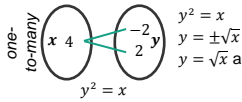

$y^2=x$
$y=\pm\sqrt{x}$
$y=\sqrt{x}$ and $y=-\sqrt{x}$

COMPOSITE FUNCTIONS

Let $f(x)=ln(x^2+1)$ and $g(x)=2\sqrt{x}$, find:

1 $f\circ g(x)$
$=f(2\sqrt{x})=ln\left[\left(2\sqrt{x}\right)^2+1\right]=\ln(4x+1)$

2 Find $g(x)$ given $f\circ g(x)$ and $f(x)$
$f\circ g(x)=f(g(x))$
$\ln(4x+1)=ln(g(x)^2+1)$
Hence $g(x)^2=4x$ and $g(x)=\sqrt{4x}=2\sqrt{x}$

3 Find $f(x)$ given $f\circ g(x)$ and $g(x)$
Let $g(x)=2\sqrt{x}=u$
Solve $2\sqrt{x}=u$ for x: $x=\left(\frac{u}{2}\right)^2$
$f(g(x))=\ln(4x+1)=\ln\left[4\left(\frac{u}{2}\right)^2+1\right]$
$=\ln(u^2+1)\therefore f(u)=\ln(u^2+1)$
Change u to x: $f(x)=\ln(x^2+1)$

4 Let $f(x)=1+\sqrt{x-2}$ and $g(x)=\frac{1}{x-5}$, find the domain and range of $g\circ f(x)$

$g\circ f(x)=\frac{1}{1+\sqrt{x-2}-5}=\frac{1}{\sqrt{x-2}-4}$
Step 1: Find domain of inside function $f(x)$
Domain of $f(x)=\{x\in\mathbb{R}:x\geq2\}$
Step 2: Find domain of $g\circ f(x)$
Solve $\sqrt{x-2}-4\neq0$, $x-2\neq16$, $x\neq18$
Natural domain of $g\circ f(x)=\{x\in\mathbb{R}:x\neq18\}$
Step 3: The domain of $g\circ f(x)$ is the intersection of the two previous domains
Domain of $g\circ f(x)=\{x\in\mathbb{R}:x\geq2,x\neq18\}$
Step 4: To find the range of $g\circ f(x)$, analyse the critical points from the domain:
- For critical points that are $\leq,\geq$ substitute them directly into $g\circ f(x)$
- For critical points that are $\neq,<,>$ substitute a number that's ever so slightly lower and higher into $g\circ f(x)$
- Also substitute $\infty,-\infty$ into $g\circ f(x)$

$g\circ f(2)=-0.25$
$g\circ f(18.001)\rightarrow\infty$ and $g\circ f(17.999)\rightarrow-\infty$
$g\circ f(\infty)\rightarrow0$ and $g\circ f(-\infty)=N/A$
Range of $g\circ f(x)=\{g\circ f(x)\in\mathbb{R}:$
$g\circ f(x)\leq-0.25,g\circ f(x)>0\}$

INVERSE FUNCTIONS

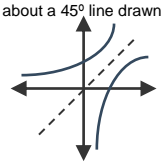

Inverse functions are diagonally symmetrical about a 45º line drawn through a set of axes.

Step 1: solve the function for x.
Step 2: swap all x's with y's, this new equation, is the inverse.

Inverse Function Rules

$f\circ f^{-1}(x)=f(f^{-1}(x))=x$
$f^{-1}\circ f(x)=f^{-1}(f(x))=x$

1 Determine $f^{-1}(x)$ of $f(x)=ln(x+3)+1$
$f^{-1}(x)$ is the inverse of $f(x)$:
$f(x)=y=\ln(x+3)+1\rightarrow y-1=\ln(x+3)$
$e^{y-1}=x+3\rightarrow e^{y-1}-3=x\rightarrow y=e^{x-1}-3$

2 Prove that $f(x)=2x-3$ and $g(x)=0.5x+1.5$ are inverse functions.
$f(g(x))=2(0.5x+1.5)-3=x+3-3=x$

FUNCTIONS

RECIPROCAL FUNCTIONS

Sketch $1/f(x)$ given $f(x)$

- Any x - intercepts on $f(x)$ are vertical asymptotes on $1/f(x)$
- Any intersections that $f(x)$ has with $y = 1$ or $y = -1$ are points on $1/f(x)$
- As $f(x)$ approaches ∞ or $-\infty$ it moves toward the x - axis on $1/f(x)$

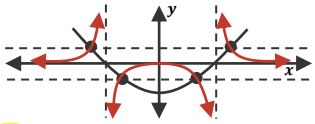

1 Sketch the function $y = \frac{1}{x^2-2}$

Let $f(x) = x^2 - 2$ and hence, $\frac{1}{f(x)} = \frac{1}{x^2-2}$

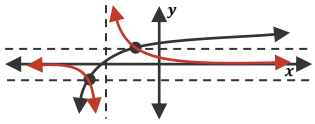

2 Sketch the function $y = \frac{1}{\ln(x+4)}$

Let $f(x) = \ln(x+4)$ and hence, $\frac{1}{f(x)} = \frac{1}{\ln(x+4)}$

ABSOLUTE VALUE FUNCTIONS

- **Sketch $|f(x)|$:** Any points below the x - axis are reflected in the x - axis and any points above the x - axis aren't changed.
- **Sketch $f(|x|)$:** Reflects functions that cannot have negative x values (e.g. square root and logarithm functions) in the y – axis.

1 If $f(x) = x^2 - 3$, sketch $|f(x)|$

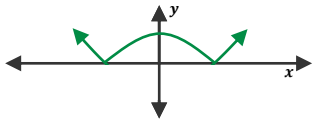

2 If $f(x) = \sqrt{x-2}$, sketch $f(|x|)$

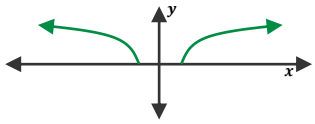

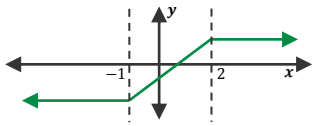

3 Sketch $y = |x+1| - |x-2|$

Solve each individual absolute value brackets for when it equals each individual absolute value brackets for when it equals 0: $|x+1| = 0$, $x = -1$ and $|x-2| = 0$, $x = 2$

Hence, $x = 1,2$ are the critical values.

Create a x/y table with each critical value above. Insert columns between each critical value and choose a random number between them. Solve the entire table for y:

x	-2	-1	0	2	3
y	-3	-3	-1	3	3

POLYNOMIAL FRACTION FUNCTIONS

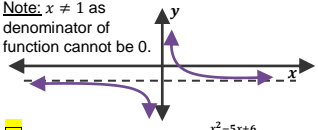

1 Sketch the function $y = \frac{-3+4x-x^2}{x^2-x}$

$= \frac{-(x^2-4x+3)}{x(x-1)} = \frac{-(x-3)(x-1)}{x(x-1)}$

$= \frac{-(x-3)}{x} = \frac{3-x}{x} = \frac{3}{x} - 1$

- Vertical asymptote @ $x = 0$
- Horizontal asymptote @ $y = -1$

Note: $x \neq 1$ as denominator of function cannot be 0.

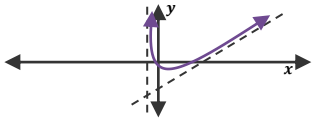

2 Sketch the function $y = \frac{x^2-5x+6}{x+1}$

Using polynomial long division (on the right):

$propFrac\left(\frac{x^2-5x+6}{x+1}\right) = x - 6 + \frac{12}{x+1}$

- Oblique asymptote @ $y = x - 6$
- Vertical asymptote @ $x = -1$

ABSOLUTE VALUE

Absolute Value Piecewise Function

$$|x| = \begin{cases} x & x \geq 0 \\ -x & x < 0 \end{cases}$$

1 If $f(x) = x + 2$ and $g(x) = (x+1)^2 - 5$, solve $|f(x)| = |g(x)|$

$|g(x)| = |x^2 + 2x - 4| = |x + 2| = |f(x)|$

Solving for when absolute value is positive:

$x^2 + 2x - 4 = x + 2 \rightarrow x^2 + x - 6 = 0$

$(x+3)(x-2) = 0 \rightarrow x = -3,2$

Solving for when absolute value is negative:

$x^2 + 2x - 4 = -x - 2 \rightarrow x^2 + 3x - 2 = 0$

$x = \frac{-b \pm \sqrt{b^2 - 4ac}}{2a} = \frac{-3 \pm \sqrt{9+8}}{2}$

$= \frac{-3 \pm \sqrt{17}}{2} = 0.5616, -3.5616$

$x = -3, 2, 0.5616, -3.5616$

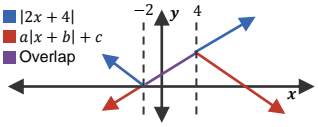

2 If $|2x+4| = a|x+b| + c$, determine the values of the real constants a, b and c that over the domain $\{x \in \mathbb{R}: -2 \leq x \leq 4\}$

In order for two absolute functions to be equal over a given domain, the two functions cannot have the same concavity:

From the graph, we can find the signs for the values for a, b and c: a is negative (concave), b is negative (positive x - intercept) and c is positive (positive y – intercept). Hence, when $x = 4, y = 12 \rightarrow c = 12$. Also, $b = -4$ as there is a cusp at $x = 4$ and substituting $(-2,0)$ into $y = a|x-4| + 12$ gives $a = -2$.

PARTIAL FRACTIONS

- Partial Fractions: ClassPad → Main → Action → Transformation → Expand

$expand(equation, x)$

- ClassPad output:

$expand\left(\frac{3x+11}{x^2-x-6}, x\right) = \frac{4}{x-3} - \frac{1}{x+2}$

1 Simplify $\frac{3x+11}{x^2-x-6}$

$\frac{3x+11}{x^2-x-6} = \frac{3x+11}{(x-3)(x+2)} = \frac{A}{x-3} + \frac{B}{x+2}$

$\frac{3x+11}{x^2-x-6} = \frac{A(x+2)+B(x-3)}{(x-3)(x+2)}$

$3x + 11 = A(x+2) + B(x-3)$

$3x + 11 = Ax + 2A + Bx - 3B$

Hence, $3 = A + B$ and $11 = 2A - 3B$

Simultaneously solving on the ClassPad:

$A = 4, B = -1$

2 Simplify $\frac{x^2-29x+5}{(x-4)^2(x^2+3)}$

$\frac{x^2-29x+5}{(x-4)^2(x^2+3)} = \frac{A}{x-4} + \frac{B}{(x-4)^2} + \frac{Cx+D}{x^2+3}$

$x^2 - 29x + 5 = A(x-4)(x^2+3) + B(x^2+3) + (Cx+D)(x-4)^2$

$= (A+C)x^3 + (-4A + B - 8C + D)x^2 + (3A + 16C - 8D)x - 12A + 3B + 16D$

Equating co-efficients and solving:

$$\left.\begin{array}{ll} x^3: & A + C = 0 \\ x^2: & -4A + B - 8C + D = 1 \\ x^1: & 3A + 16C - 8D = -29 \\ x^0: & -12A + 3B + 16D = 5 \end{array}\right\} \Rightarrow \begin{array}{l} A = 1 \\ B = -5 \\ C = -1 \\ D = 2 \end{array}$$

POLYNOMIAL LONG DIVISION

- Polynomial Long Division: ClassPad → Main → Action → Transformation → Fraction → propFrac

$propFrac(equation\ 1/equation\ 2)$

- ClassPad output:

$propFrac\left(\frac{x^2-9x-10}{x+1}\right) = x - 10$

1 Determine $\frac{3x^3 - 5x^2 + 10x - 3}{3x+1}$

$$\begin{array}{r} 1x^2 - 2x + 4 \\ 3x+1\overline{)\,3x^3 - 5x^2 + 10x - 3} \\ -\quad 3x^3 + 1x^2 \qquad\qquad \\ \hline -6x^2 + 10x \qquad \\ -\quad -6x^2 - 2x \qquad \\ \hline +12x - 3 \\ -\quad +12x + 4 \\ \hline -7 \end{array}$$

$= x^2 - 2x + 4 - \frac{7}{3x+1}$

Step 1: divide the highest order polynomials and multiply this answer by the divisor.

Step 2: subtract the two equations

Step 3: repeat steps 1 and 2 until a single number remains.

3-D VECTORS

SYSTEMS OF LINEAR EQUATIONS

- Echelon Form: ClassPad → Main → Action → Matrix → Calculation → ref

$ref\left(\begin{bmatrix} a & b & c & d \\ e & f & g & h \\ i & j & k & l \end{bmatrix}\right)$ This returns the matrix in echelon form.

- ClassPad output:

$ref\left(\begin{bmatrix} 2 & 6 & 4 & 14 \\ 6 & 12 & 3 & 18 \\ 4 & 10 & 6 & 22 \end{bmatrix}\right) = \begin{bmatrix} 1 & 3 & 2 & 7 \\ 0 & 1 & 1.5 & 4 \\ 0 & 0 & 1 & 2 \end{bmatrix}$

- Reduced Echelon Form: ClassPad → Main → Action → Matrix → Calculation → rref

$rref\left(\begin{bmatrix} a & b & c & d \\ e & f & g & h \\ i & j & k & l \end{bmatrix}\right)$ This returns the matrix in reduced echelon form (i.e. will give the answers for x, y and z).

- ClassPad output:

$rref\left(\begin{bmatrix} 2 & 6 & 4 & 14 \\ 6 & 12 & 3 & 18 \\ 4 & 10 & 6 & 22 \end{bmatrix}\right) = \begin{bmatrix} 1 & 0 & 0 & 0 \\ 0 & 1 & 0 & 1 \\ 0 & 0 & 1 & 2 \end{bmatrix}$

SOLUTIONS OF LINEAR EQUATIONS

There are three types of solutions for a system of linear equations. To solve for these different solutions, the last row of matrix in echelon form must have the following forms:

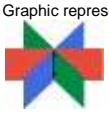

- **Infinite Solutions:** more than 1 solution
  - Graphic representation:

The three planes produce an intersection that is a line.

  - Last row of matrix in echelon has the form:

$[0 \quad 0 \quad 0 \quad | \quad 0]$

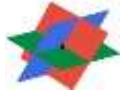

- **Unique Solution:** only 1 solution
  - Graphic representation:

The three planes have a single point of intersection.

  - Last row of matrix in echelon has the form:

$[0 \quad 0 \quad A \quad | \quad B] \quad A.B \neq 0$

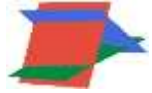

- **No Solutions:** 0 solutions
  - Graphic representation:

None of the three planes have a common intersection.

  - Last row of matrix in echelon has the form:

$[0 \quad 0 \quad 0 \quad | \quad B] \quad B \neq 0$

LINEAR EQUATIONS EXAMPLES

1 Reduce this matrix to echelon form

$$\left[\begin{array}{ccc|c} 1 & 1 & 1 & 3 \\ 1 & 2 & 7+a & 5 \\ 2 & 3 & a^2+2 & a+10 \end{array}\right]$$

Note: ensure that row operations are written aside the matrix.

$$\left[\begin{array}{ccc|c} 1 & 1 & 1 & 3 \\ 0 & 1 & 6+a & 2 \\ 0 & 1 & a^2 & a+4 \end{array}\right] \begin{array}{l} r_1 \\ r_2 - r_1 \\ r_3 - 2r_1 \end{array}$$

$$\left[\begin{array}{ccc|c} 1 & 1 & 1 & 3 \\ 0 & 1 & 6+a & 2 \\ 0 & 0 & a^2-a-6 & a+2 \end{array}\right] \begin{array}{l} r_1 \\ r_2 \\ r_3 - r_2 \end{array}$$

Using the matrix above, find a that gives:

2 No solutions

Last row in form of: $[0 \quad 0 \quad 0 \quad | \quad B]$ $B \neq 0$

$\therefore a^2 - a - 6 = 0$ and $a + 2 \neq 0$

Solving to get $a = 3, -2$ and $a \neq -2$

$\therefore a = 3$ gives no solutions

3 Infinite solutions

Last row in form of: $[0 \quad 0 \quad 0 \quad | \quad 0]$

$\therefore a^2 - a - 6 = 0$ and $a + 2 = 0$

Solving to get $a = 3, -2$ and $a = -2$

$\therefore a = -2$ gives no solutions

4 A unique solution

Last row in form of: $[0 \quad 0 \quad A \quad | \quad B]$ $A, B \neq 0$

$\therefore a^2 - a - 6 \neq 0$ and $a + 2 \neq 0$

Solving to get $a \neq 3, -2$ and $a \neq -2$

$\therefore a \neq -2$ gives unique solution ($a \in \mathbb{R}: a \neq -2$)

DRAWING LINES

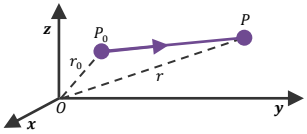

Parametric form of vector equation of a line

- $x = a + \lambda d$, $y = b + \lambda e$, $z = c + \lambda f$ where:
  - (a, b, c) is r_0 and (d, e, f) is $r - r_0$
  - λ determines the magnitude and direction

Cartesian equation of a line

- $\frac{x-a}{d} = \frac{y-b}{e} = \frac{z-c}{f}$ where:
  - (a, b, c) is r_0 and (d, e, f) is $r - r_0$

DRAWING PLANES

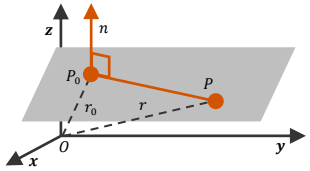

Vector Equation of a Plane

- $(r - r_0).n = 0$ where:
  - P and P_0 are points on the plane
  - n is normal (perpendicular) to the plane
  - This equation can be simplified to: $r.n - r_0.n = 0 \rightarrow r.n = r_0.n \rightarrow r.n = c$

Cartesian Equation of a Plane

- $Ax + By + Cz + D = 0$ where:
  - A, B, C and D are real-valued parameters
  - Vector (A, B, C) is normal (perpendicular) to the plane

VECTOR RULES

- Given $\tilde{x} = (a, b, c)$ and $\tilde{y} = (d, e, f)$:

General Vector Rules

$\overrightarrow{XY} = \tilde{y} - \tilde{x}$	$\lvert x \rvert = \sqrt{a^2 + b^2 + c^2}$
$\lvert \overrightarrow{XY} \rvert = \sqrt{(d-a)^2 + (e-b)^2 + (f-c)^2}$	

Unit Vector $(\hat{x})$

- Returns vector with the same direction but with a magnitude of 1.

$\hat{x} = \frac{x}{\lvert x \rvert}$	$\lvert \hat{x} \rvert = 1$

Dot Product $(x.y)$

- Dot product gives scalar result (a number).

$x.y = (a \times d) + (b \times e) + (c \times f)$	
$x.y = \lvert x \rvert \lvert y \rvert cos\theta$	$x.x = \lvert x \rvert^2$
x and y are perpendicular if $x.y = 0$	
$dotP([a,b,c],[d,e,f])$ ClassPad → Main → Action → Vector → dotP	

Cross Product $(x \times y)$

- Cross product gives vector result (a vector).

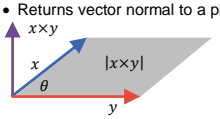

- Returns vector normal to a plane.

$|x \times y|$ is area of the parallelogram with sides x and y.

$x \times y = (bf - ce, cd - af, ae - bd)$
$x \times y = \hat{n}\lvert x \rvert \lvert y \rvert sin\theta$ Where $\hat{n}$ is the unit vector perpendicular to vectors x and y
$crossP([a,b,c],[d,e,f])$ ClassPad → Main → Action → Vector → crossP

VECTOR EXAMPLES

1 Vector equation of a line passing through two given points

Points A and B have co-ordinates $(2, 1, -3)$ and $(4, 5, -1)$ respectively.

$\overrightarrow{AB} = \tilde{b} - \tilde{a} = 2i + 4j + 2k$ and hence,

$r = (2i + j - 3k) + \lambda(2i + 4j + 2k)$

2 Test if a point is perpendicular to a line

Point to test is $A(1, 2, 1)$ and the equation of the line is $r = (i + 2j + 3k) + \lambda(4i + 2j - 8k)$

$(i + 2j + k).(4i + 2j - 8k) = 4 + 4 - 8 = 0$

Hence, the point is perpendicular to the line.

3 Intersection of two moving vectors

Find point of intersection between the lines $A = (-7i + 9j - 5k) + \lambda(5i - 4j + 2k)$ and $B = (-6i - 5j + 2k) + \mu(9i + 6j - 3k)$

Solve the i, j and k parts for λ and μ:

$-7 + 5\lambda = -6 + 9\mu$, $9 - 4\lambda = -5 + 6\mu$ and $-5 + 2\lambda = 2 - 3\mu$ and hence, $\lambda = 2$, $\mu = 1$

therefore point of intersection is $(3,1,-1)$

4 Collision of two moving vectors

Find collision between moving vectors $A = (2i + 1j - 3k) + \lambda(7i + 10j - 3k)$ and $B = (5i + 28j - 6k) + \mu(6i + j - 2k)$ where velocity is measured in km/h.

Equating i – coefficients: $2 + 7\lambda = 5 + 6\mu$

Equating j – coefficients: $1 + 10\lambda = 28 + 1\mu$

Equating k – coefficients: $-3 - 3\lambda = -6 - 2\mu$

Solving the first two equations (i and j coefficients) for λ and μ: $\lambda = 3$ and $\mu = 3$

Substitute into third equation (k coefficient):

$-3 - 3(3) = -6 - 2(3) \rightarrow 6 = 6$ which is consistent so a collision occurs as times λ and μ are the same (@ $t = 3$). Finding collision point, substitute $t = 3$ back into A or B:

$A = (2i + 1j - 3k) + 3(7i + 10j - 3k)$

$= (23i + 31j - 12k)$

3-D VECTORS

VECTOR EXAMPLES

5 Intersection of two moving vectors
Find intersection between moving vectors $\boldsymbol{A} = (-7\boldsymbol{i} + 9\boldsymbol{j} - 5\boldsymbol{k}) + \lambda(5\boldsymbol{i} - 4\boldsymbol{j} + 2\boldsymbol{k})$ and $\boldsymbol{B} = (-6\boldsymbol{i} - 5\boldsymbol{j} + 2\boldsymbol{k}) + \mu(9\boldsymbol{i} + 6\boldsymbol{j} - 3\boldsymbol{k})$
Equating i – coefficients: $-7 + 5\lambda = -6 + 9\mu$
Equating j – coefficients: $9 - 4\lambda = -5 + 6\mu$
Equating k – coefficients: $-5 + 2\lambda = 2 - 3\mu$
Solving the first two equations (i and j coefficients) for λ and μ: $\lambda = 2$ and $\mu = 1$
λ and μ are different hence intersection at
$A = (-7i + 9j - 5k) + 2(5i - 4j + 2k)$
$= (3i + j - k)$

6 Shortest distance between two moving vectors Find shortest distance between the two moving vectors where velocity is measured in km/h.
$\boldsymbol{A} = (2\boldsymbol{i} + \boldsymbol{j} - 3\boldsymbol{k}) + \lambda(7\boldsymbol{i} + 10\boldsymbol{j} - 3\boldsymbol{k})$ and $\boldsymbol{B} = (-5\boldsymbol{i} + 20\boldsymbol{j} + \boldsymbol{k}) + \mu(-3\boldsymbol{i} - \boldsymbol{j} + 7\boldsymbol{k})$
$\vec{d} = \overrightarrow{BA} + ({}_AV_B)t$ and $\vec{d} \cdot {}_AV_B = 0$ where:
- $\vec{d}$: shortest displacement between A and B
- $\overrightarrow{BA} = \tilde{a} - \tilde{b}$: vector between A and B
- ${}_AV_B = V_A - V_B$: relative velocity of B to A

$\overrightarrow{BA} = \begin{bmatrix} 7 \\ -19 \\ -4 \end{bmatrix}$ and ${}_AV_B = \begin{bmatrix} 7 \\ 10 \\ -3 \end{bmatrix} - \begin{bmatrix} -3 \\ -1 \\ 7 \end{bmatrix} = \begin{bmatrix} 10 \\ 11 \\ -10 \end{bmatrix}$

$\vec{d} = \overrightarrow{BA} + ({}_AV_B)t = \begin{bmatrix} 7 \\ -19 \\ -4 \end{bmatrix} + t\begin{bmatrix} 10 \\ 11 \\ -10 \end{bmatrix}$

Using ClassPad to find time, $\vec{d} \cdot {}_AV_B$
$= dotP\left(\begin{bmatrix} 7 \\ -19 \\ -4 \end{bmatrix} + t\begin{bmatrix} 10 \\ 11 \\ -10 \end{bmatrix}, \begin{bmatrix} 10 \\ 11 \\ -10 \end{bmatrix}\right) = 0.308\ hr$

Using ClassPad to find distance,
$= \left|\begin{bmatrix} 7 \\ -19 \\ -4 \end{bmatrix} + 0.308\begin{bmatrix} 10 \\ 11 \\ -10 \end{bmatrix}\right| = 19.89km$

7 Vector equation of a plane
A plane contains the point $(5, -7, 2)$ and has a normal parallel to $(3, 0, -1)$
$\begin{bmatrix} x-5 \\ y+7 \\ z-2 \end{bmatrix} \cdot \begin{bmatrix} 3 \\ 0 \\ -1 \end{bmatrix} = 0$ hence, $\begin{bmatrix} x \\ y \\ z \end{bmatrix} \cdot \begin{bmatrix} 3 \\ 0 \\ -1 \end{bmatrix} = 13$

8 Locating where a line intersects with a plane A plane contains the point $(5, -7, 2)$ and has a normal parallel to $(3, 0, -1)$, where does it intersect with the line $\boldsymbol{A} = (-10\boldsymbol{i} + 4\boldsymbol{j} - 9\boldsymbol{k}) + \lambda(2\boldsymbol{i} + \boldsymbol{j} - 6\boldsymbol{k})$
$\begin{bmatrix} -10 + 2\lambda \\ 4 + \lambda \\ -9 - 6\lambda \end{bmatrix} \cdot \begin{bmatrix} 3 \\ 0 \\ -1 \end{bmatrix} = 13$ Solving on ClassPad
$\lambda = 17/6$ and substituting into $A = \begin{bmatrix} -26/6 \\ 41/6 \\ -26 \end{bmatrix}$

9 Equation of a plane using three non-collinear points Find the equation of a plane that passes through the points $\boldsymbol{A}(1, 1, 1)$, $\boldsymbol{B}(-1, 1, 0)$ and $\boldsymbol{C}(2, 0, 3)$
$\overrightarrow{AB} = (-2, 0, -1)$ and $\overrightarrow{AC} = (1, -1, 2)$
$\overrightarrow{AB} \times \overrightarrow{AC} = (-1, 3, 2)$ and hence equation of the plane is $-x + 3y + 2z + D = 0$. Sub any point to find D: $-(2) + 3(0) + 2(3) + D = 0$
$D = -4$ hence $-x + 3y + 2z - 4 = 0$

10 Cartesian equation of a sphere
Find the radius and co-ordinates of the centre of the sphere with the equation $\boldsymbol{x^2 + y^2 + z^2 + 2x + 4y - 6z - 50 = 0}$
$x^2 + y^2 + z^2 + 2x + 4y - 6z = 50$
$LHS = (x + 1)^2 + (y + 2)^2 + (z - 3)^2$
$RHS = 50 + 1 + 4 + 9 = 64 = 8^2$
Hence, centre at $(-1, -2, 3)$ and radius of 8.

11 Cartesian equation of a hyperbola
Find the cartesian equation of the hyperbola with the vector equation $\boldsymbol{A} = [3\tan(t)]\boldsymbol{i} + [4\sec(t)]\boldsymbol{j}$
$\frac{x}{3} = \tan(t)$ and $\frac{y}{4} = \sec(t)$
$1 + \tan^2\theta = \sec^2\theta \rightarrow 1 + \left(\frac{x}{3}\right)^2 = \left(\frac{y}{4}\right)^2$
$1 + \frac{x^2}{9} = \frac{y^2}{16} \rightarrow \frac{y^2}{16} - \frac{x^2}{9} = 1$

12 Vectors in practice

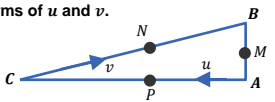

Triangle ABC is below with the midpoints of each side M, N and P shown. Let $\overrightarrow{AC} = \boldsymbol{u}$ and $\overrightarrow{CB} = \boldsymbol{v}$. Express $\overrightarrow{AN} + \overrightarrow{CM} + \overrightarrow{BP}$ in terms of $\boldsymbol{u}$ and $\boldsymbol{v}$.

$\overrightarrow{AN} = u + \frac{1}{2}v$
$\overrightarrow{CM} = -u + \frac{1}{2}(u + v) = \frac{1}{2}v - \frac{1}{2}u$
$\overrightarrow{BP} = -\frac{1}{2}u - v$
$\overrightarrow{AN} + \overrightarrow{CM} + \overrightarrow{BP} = u + \frac{1}{2}v + \frac{1}{2}v - \frac{1}{2}u + -\frac{1}{2}u - v = u - u + v - v = 0$

CALCULUS

TRIGONOMETRY IDENTITIES

Reciprocal Identities

$\sin(x) = \frac{1}{cosec(x)}$	$\cos(x) = \frac{1}{sec(x)}$	$\tan(x) = \frac{1}{cot(x)}$
$cosec(x) = \frac{1}{sin(x)}$	$sec(x) = \frac{1}{cos(x)}$	$cot(x) = \frac{1}{tan(x)}$

Pythagorean Identities

$\sin^2\theta + \cos^2\theta = 1$	$1 + \tan^2\theta = \sec^2\theta$

Quotient Identities

$\tan(x) = \frac{\sin(x)}{\cos(x)}$	$\cot(x) = \frac{\cos(x)}{\sin(x)}$

Co-Function Identities

$\sin\left(\frac{\pi}{2} - x\right) = \cos(x)$	$\cos\left(\frac{\pi}{2} - x\right) = \sin(x)$

Parity Identities (Even and Odd)

$\sin(-x) = -sin(x)$	$\cos(-x) = \cos(x)$
$\tan(-x) = -\tan(x)$	$\sec(-x) = \sec(x)$

Sum and Difference

$\sin(x \pm y) = \sin(x)\cos(y) \pm \cos(x)\sin(y)$
$\cos(x \pm y) = \cos(x)\cos(y) \mp \sin(x)\sin(y)$
$\tan(x \pm y) = \frac{\tan(x) \pm \tan(y)}{1 \mp \tan(x)\tan(y)}$

Double Angle

$\cos(2x) = \cos^2(x) - \sin^2(x) = 2\cos^2(x) - 1 = 1 - 2\sin^2(x)$
$\sin(2x) = 2\sin(x)\cos(x)$
$\tan(2x) = \frac{2\tan(x)}{1 - \tan^2(x)}$

Power Reducing

$\sin^2(x) = \frac{1 - \cos(2x)}{2}$	$\cos^2(x) = \frac{1 + \cos(2x)}{2}$

Limits of Sine and Cosine

$\lim_{x \to 0} \frac{\sin(x)}{x} = 1$	$\lim_{x \to 0} \frac{1 - cos(x)}{x} = 0$

DIFFERENTIATION RULES

Product, Quotient and Chain Rules

$y = uv \rightarrow \frac{dy}{dx} = u'v + uv'$
$y = \frac{u}{v} \rightarrow \frac{dy}{dx} = \frac{u'v - uv'}{v^2}$
$y = [f(x)]^n \rightarrow \frac{dy}{dx} = n[f(x)]^{n-1} \times f'(x)$

Common Derivatives

$y = ax^n \rightarrow \frac{dy}{dx} = n \times ax^{n-1}$
$y = e^{f(x)} \rightarrow \frac{dy}{dx} = f'(x) \times e^{f(x)}$
$y = \frac{1}{x} = x^{-1} \rightarrow \frac{dy}{dx} = \frac{-1}{x^2} = -x^{-2}$
$y = \pm sin(x) \rightarrow \frac{dy}{dx} = \pm cos(x)$
$y = \pm cos(x) \rightarrow \frac{dy}{dx} = \mp sin(x)$
$y = \pm tan(x) \rightarrow \frac{dy}{dx} = \pm\sec^2(x) = \frac{\pm 1}{\cos^2(x)}$
$y = ln[f(x)] \rightarrow \frac{dy}{dx} = \frac{f'(x)}{f(x)}$
$y = a^x \rightarrow \frac{dy}{dx} = \ln(a) \times a^x$

INTEGRATION RULES

Integral Rules

$\int_a^b f(x) = -\int_b^a f(x)$
$\int ax^n\ dx = a\int x^n\ dx$

Fundamental Theorem of Calculus

$\frac{d}{dx}\left(\int_a^x f(t)dt\right) = f(x)$
$\int_a^b f'(x)dx = f(b) - f(a)$

Integration by Parts

$\int uv'\ dx = uv - \int u'v\ dx$

Area Between Curves

$\int_a^b {}^{upper}_{curve} dx - \int_a^b {}^{lower}_{curve} dx$

INTEGRATION RULES

Common Integrals

$\int x^n dx = \frac{x^{n+1}}{n+1} + c$
$\int f'(x) \times [f(x)]^n\ dx = \frac{[f(x)]^{n+1}}{n+1} + c$
$\int e^{f(x)}\ dx = \frac{e^{f(x)}}{f'(x)} + c$
$\int \frac{f'(x)}{f(x)}\ dx = \ln\lvert f(x)\rvert + c$
$\int sin(x)\ dx = -cos(x) + c$
$\int cos(x)\ dx = sin(x) + c$
$\int sec^2(x)\ dx = tan(x) + c$

IMPLICIT DIFFERENTIATION

1 The point (a, b) lies on the curves $x^2 - y^2 = 5$ and $xy = 6$. Prove that the tangents to these curves at (a, b) are perpendicular.
Differentiating $x^2 - y^2$ with respect to x:
$x^2 - y^2 = 5 \rightarrow 2x - 2y\frac{dy}{dx} = 0 \rightarrow \frac{dy}{dx} = \frac{x}{y}$
At point (a, b) the slope is $m_1 = \frac{x}{y}$
Differentiating $xy = 6$ with respect to x:
$xy = 6 \rightarrow y + x\frac{dy}{dx} = 0 \rightarrow \frac{dy}{dx} = -\frac{y}{x}$
At point (a, b) the slope is $m_2 = -\frac{y}{x}$
Lines are perpendicular if $m_1 \times m_2 = -1$
$m_1 \times m_2 = \frac{x}{y} \times -\frac{y}{x} = -1$

2 Find the gradient at the point $(2, -1)$ on the curve $x + x^2y^3 = -2$
Differentiating with respect to x:
$1 + 2xy^3 + x^2 3y^2\frac{dy}{dx} = 0 \rightarrow \frac{dy}{dx} = \frac{-1 - 2xy^3}{x^2 3y^2}$
$\left.\frac{dy}{dx}\right|_{x=2, y=-1} = \frac{-1 - 2 \times 2 \times (-1)^3}{2^2 \times 3 \times (-1)^2} = \frac{1}{4}$

3 Determine the derivative of $\sqrt{x} + \sqrt{y} = 1$
Differentiating with respect to x:
$\frac{1}{2\sqrt{x}} + \frac{1}{2\sqrt{y}}\frac{dy}{dx} = 0 \rightarrow \frac{dy}{dx} = -\sqrt{\frac{y}{x}}$

4 Find the co-ordinates of the points where the tangent to the curve $x^2 + 2xy + 3y^2 = 18$ is horizontal.
Differentiating with respect to x:
$2x + 2y + 2x\frac{dy}{dx} + 6y\frac{dy}{dx} = 0$
$\frac{dy}{dx}(2x + 6y) = -2x - 2y = -\left(\frac{x + y}{x + 3y}\right)$
Solve for when $\frac{dy}{dx} = 0$ hence $x = -y$
Substitute into original: $y^2 - 2y^2 + 3y^2 = 18$
$y^2 = 9$ and hence, $y = \pm 3, x = \pm 3$

$\frac{80}{(20 + x)(20 - x)} = \frac{A(20 - x) + B(20 + x)}{40 - x^2}$
$80 = 20A - Ax + 20B + Bx$
Hence, $80 = 20A + 20B$ and $0 = B - A$
$A = 2, B = -2$ hence, integral is $\int \frac{2}{20+x} - \frac{2}{20-x}dx$
$= 2ln(|20 + x|) - 2ln(|20 - x|) + c$

DIFFERENTIAL EQUATIONS

1 A solution of a differential equation is $y = Ae^{-2t} + Be^{-t}$. When $t = 0$, it given that $y = 0$ and $\frac{dy}{dt} = 1$. Find the values of A and B.
$y = Ae^{-2t} + Be^{-t} \rightarrow \frac{dy}{dx} = -2Ae^{-2t} - Be^{-t}$
Using that $y = 0$ when $t = 0$: $0 = A + B$
Using that $\frac{dy}{dx} = 1$ when $t = 0$: $-1 = -2A - B$
Solving for A and B: $A = -1$ and $B = 1$
Hence, $y = -e^{-2t} + e^{-t}$

2 Determine the equation of the graph from the following conditions:
- **Gradient of the tangent at all points is given by $-\frac{x}{3y}$**
- **The graph passes through $(3, 1)$**

$\frac{dy}{dx} = -\frac{x}{3y} \rightarrow \int 3ydy = \int -xdx$
$\frac{3y^2}{2} = -\frac{x^2}{2} + C \rightarrow 3y^2 = -x^2 + C$
Applying initial condition (3,1):
$3(1)^2 = -(3)^2 + C \rightarrow 3 = -9 + C \rightarrow C = 12$
Hence, $2y^2 = 3x^2 + 12$

3 Determine the general solution for $y' = 6y^2x$ given that $x = 1, y = \frac{1}{25}$
$\frac{dy}{dx} = 6y^2x \rightarrow \int \frac{dy}{y^2} = \int 6xdx \rightarrow -\frac{1}{y} = 3x^2 + c$
Applying initial condition (1/25,1):
$-25 = 3 + c \rightarrow c = -28$ hence, $-\frac{1}{y} = 3x^2 - 28$

LOGISTIC EQUATION

Logistic Equation Differential Equation
- Used in biology, mathematics, economics, chemistry, probability and statistics

Form	$\frac{dP}{dt} = aP - bP^2$
Solution	$P = \frac{a}{b + ke^{-at}}$

1 Show that if $P = \frac{a}{b+ke^{-at}}$, then the derivative is in the form $\frac{dP}{dt} = aP - bP^2$
From these two equations, deduce that:
$ke^{-at} = \frac{a}{P} - b$
$\frac{dP}{dt} = a\left(\frac{a}{b + ke^{-at}}\right) - b\left(\frac{a}{b + ke^{-at}}\right)^2$
$= \frac{a^2}{b + ke^{-at}} - \frac{a^2b}{(b + ke^{-at})^2}$
$= \frac{a^2}{b + ke^{-at}}\left[\frac{1}{1} - \frac{b}{b + ke^{-at}}\right]$
$= \frac{a^2}{b + ke^{-at}}\left[\frac{b + ke^{-at} - b}{b + ke^{-at}}\right]$
$= \frac{a^2ke^{-at}}{(b + ke^{-at})^2} = \frac{a^2\left(\frac{a}{P} - b\right)}{\left(\frac{a}{P}\right)^2} = aP - bP^2$

2 If $\frac{dP}{dt} = 0.2P - 0.002P^2$, determine P as a function of t from question 1 above given that when $t = 0, P = 5$.
$\frac{0.2}{0.002 + ke^0} = 5 \rightarrow k = 0.038$
$\therefore P = \frac{0.2}{0.002 + 0.038e^{-0.2t}}$

VECTOR AND MOTION CALCULUS

Displacement, Velocity and Acceleration

Displacement	$r(t)$
Velocity	$v(t) = r'(t)$
Acceleration	$a(t) = v'(t) = r''(t)$

1 A particle is moving in m/s along a straight line and the acceleration of the particle is modelled by $a(t) = 2 - e^{\frac{-x}{2}}$. When $v = 4$, $x = 0$. Find v^2 in terms of x.
$\frac{d}{dx}\left(\frac{1}{2}v^2\right) = a(t) = 2 - e^{\frac{-x}{2}}$
$\frac{1}{2}v^2 = \int 2 - e^{\frac{-x}{2}}dx = 2x + 2e^{\frac{-x}{2}} + c$
When $v = 4$, $x = 0$ hence,
$\frac{1}{2}(16) = 0 + 2 + c$, $c = 6$
$\therefore \frac{1}{2}v^2 = 2x + 2e^{\frac{-x}{2}} + 6v^2 = 4x + 4e^{\frac{-x}{2}} + 12$

The position vector of a particle is initially at $r = -j$ cm and is moving horizontally with velocity in cm/s according to the equation $v = (3cost)i + (sint)j$

2 What is the initial acceleration?
$a(t) = v'(t) = (-3sint)i + (cost)j$

3 Find the displacement function.
$r(t) = \int v(t)dt = (3sint)i - (cost)j + c$
As initially $r = -j$, $c = 0$ hence:
$r(t) = (3sint)i - (cost)j$

3 Determine the cartesian equation of the path of the particle.
$sint = \frac{x}{3}$ and $cost = -y$
$\sin^2 t + \cos^2 t = \left(\frac{x}{3}\right)^2 + (-y)^2 = 1$
$\frac{x^2}{9} + y^2 = 1$

AREA BETWEEN CURVES

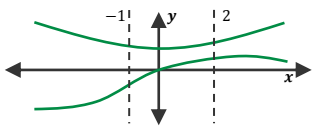

1 Determine the area between the two curves $f(x) = x^2 + 2$ and $g(x) = sin(x)$ with the condition $-1 \le x \le 2$

Upper curve is $f(x)$ and the lower curve is $g(x)$ with the bounds $x = -1$ and $x = 2$.
Hence, $A = \int_{-1}^{2} f(x) - g(x)dx$
$= \int_{-1}^{2} (x^2 + 2) - (\sin(x))dx$
$= \left[\frac{1}{3}x^3 + 2x + \cos(x)\right]_{-1}^{2}$
$= \left[\left(\frac{1}{3}(2)^3 + 2(2) + \cos(2)\right) - \left(\frac{1}{3}(-1)^3 + 2(-1) + \cos(-1)\right)\right] = 8.04$

CALCULUS

SLOPE (GRADIENT FIELDS)

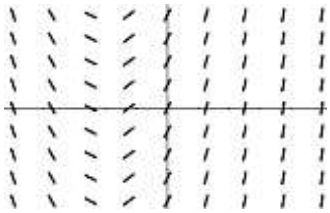

1 Determine a general differential equation for the following slope field and explain your reasoning.

$$\frac{dy}{dx} = ax + b$$

- Quadratic equation formed by isoclines.
- Convex nature, hence a is positive.
- x-intercept on the negative x-axis, hence b is positive.

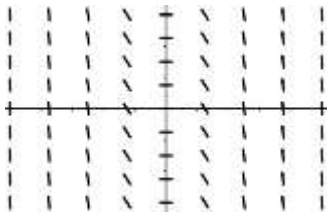

2 Determine a general differential equation for the following slope field and explain your reasoning.

$$\frac{dy}{dx} = -ax^2 - b$$

- Isoclines are all have negative gradient, hence cubic function.
- Point of inflection is on the y-axis.
- Consistent negative isoclines indicate negative gradient.

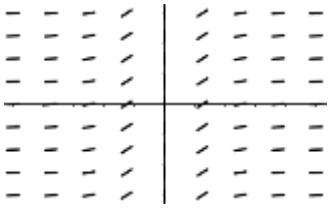

3 Determine a general differential equation for the following slope field and explain your reasoning.

$$\frac{dy}{dx} = \frac{a}{x^2} + b$$

- Hyperbolic function formed by isoclines.
- Gradient is ∞ at $x = 0$, hence vertical asymptote at $x = 0$
- Power of x must be even as gradient of positive x-values is positive as well as negative x-values.

SIMPLE HARMONIC MOTION

Simple Harmonic Motion Rules

- A: amplitude of the motion
- α or β: angles of phase
- v: velocity and x: displacement

$\frac{d^2x}{dt^2} = -k^2x$	
$x = A\sin(kt + \alpha)$	$x = A\cos(kt + \beta)$
$v^2 = k^2(A^2 - x^2)$	

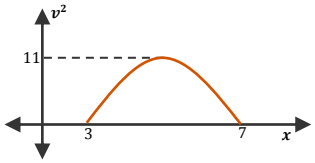

1 A particle is moving in m/s along the x-axis in simple harmonic motion. The parabola below shows v^2 as a function of x.

Determine the values of a, c and n in the equation $v^2 = n^2(a^2 - (x - c)^2)$.

$c = 5$ as the particle oscillated about $x = 5$

$a = 2$ as the amplitude is $5 - 3 = 2$ or $7 - 5 = 2$

Hence, $11 = n^2(4 - (x - 5)^2)$

As $v^2 = 11$ when $x = 5$, $11 = 4n^2 \rightarrow n = \frac{\sqrt{11}}{2}$

INCREMENTAL FORMULA

Incremental Formula (small change)

$$\delta y \approx \frac{dy}{dx} \times \delta x$$

1 A differential equation has a point at $(5, 6)$ and $\frac{dy}{dx} = xy - x^2$. Determine an estimate for y when $x = 5.2$.

Using Euler's method with $\delta x = 0.1$

x	y	$\frac{dy}{dx}$	$\delta y \approx \frac{dy}{dx} \times \delta x$
5	6	5	0.5
5.1	6.5	7.14	0.714
5.2	7.214		

Estimate is $y = 7.214$

RELATED RATES

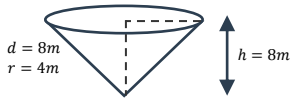

1 An inverted cone $8m$ tall has an upper diameter of $8m$ and is filling with water at a rate of $2m^3/min$. At what rate is the water level rising in the container when the depth of water is exactly $3.5m$?

From the question, substitute $r = \frac{h}{2}$ into volume

$\therefore V = \frac{1}{3}\pi r^2 h = \frac{1}{12}\pi h^3 \rightarrow \frac{dV}{dh} = \frac{1}{4}\pi h^2$

To find $\frac{dh}{dt}$ when $h = 3.5$:

$\frac{dh}{dt} = \frac{dh}{dV} \times \frac{dV}{dt} = \frac{4}{\pi h^2} \times 2 = \frac{4}{\pi(3.5)^2} \times 2$

$= \frac{8}{\pi(3.5)^2} = \frac{32}{49\pi} m/min$

VOLUMES OF REVOLUTION

Revolution about the x-axis

- a and b: are bounds on the x-axis

$$V = \pi \int_a^b y^2 dx$$

Revolution about the y-axis

- a and b: are bounds on the y-axis

$$V = \pi \int_a^b x^2 dy$$

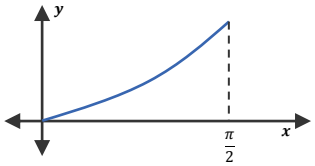

1 Determine the region bounded by the line $x = \frac{\pi}{2}$ and $y = 3\tan\left(\frac{x}{3}\right)$ rotated around the x-axis.

$V = \pi \int_a^b y^2 dx = \pi \int_0^{\pi/2} \left(3\tan\left(\frac{x}{3}\right)\right)^2 dx$

$\left(3\tan\left(\frac{x}{3}\right)\right)^2 = 9\tan^2\left(\frac{x}{3}\right) = 9\sec^2\left(\frac{x}{3}\right) + 9$

$= \pi \int_0^{\frac{\pi}{2}} 9\sec^2\left(\frac{x}{3}\right) - 9\, dx$

$= \pi \left[27\tan\left(\frac{x}{3}\right) - 9x\right]_0^{\frac{\pi}{2}} = \frac{-9\pi}{2} + 9\sqrt{3}\pi$

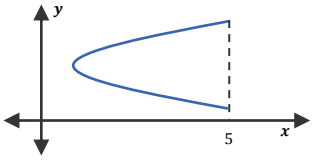

2 Determine the volume of the region in between the functions $x = y^2 - 6y + 10$ and $x = 5$ rotated around the y-axis.

Determine the points of intersection:

$5 = y^2 - 6y + 10 \rightarrow 0 = y^2 - 6y + 5$

$0 = (y - 5)(y - 1) \rightarrow y = 1, 5$

Hence, points of intersection are $(5,1)$ and $(5,5)$

Inner radius $= y^2 - 6y + 10$

Outer radius $= 5$

Revolution around y-axis $= \pi \int_a^b x^2 dy$

Hence, this question can be treated as an area between two curves question with respect to the y-axis.

$\therefore x^2 = [(outer\ radius)^2 - (inner\ radius)^2]$

$= [(5)^2 - (y^2 - 6y + 10)^2]$

$= [-75 + 120y - 56y^2 + 12y^3 - y^4]$

Finding volume:

$V = \pi \int_1^5 -75 + 120y - 56y^2 + 12y^3 - y^4 dy$

$= \pi \left[-75y + 60y^2 - \frac{56}{3}y^3 + 3y^4 - \frac{1}{5}y^5\right]_1^5$

$= \frac{1088}{15}\pi = 227.87\ units^2$

STATISTICAL INFERENCE

RANDOM SAMPLES

Population Notation

- μ: population mean
- σ: population standard deviation
- σ^2: variance

Sample Notation

- $\bar{X}$: sample mean
- n: sample size
- If $n \geq 30$, regardless of the prior distribution, the sample data will become normally distributed with parameters:
  - Mean: $\bar{X}$
  - Standard Deviation: $\frac{\sigma}{\sqrt{n}}$

Z-Score $Z \sim N(0, 1)$

$$Z = \frac{X - \mu}{\sigma}$$

Sample Size

- d: value of the difference from the mean.

$$n = \left(\frac{z \times \sigma}{d}\right)^2$$

CONFIDENCE INTERVALS

Confidence Intervals

- z: z-score for a given confidence interval

$$\bar{X} - z\frac{\sigma}{\sqrt{n}} \leq \mu \leq \bar{X} + z\frac{\sigma}{\sqrt{n}}$$

Common Confidence Intervals (z-scores)

99% CI	2.58
95% CI	1.96
90% CI	1.645

- Custom Confidence Interval: ClassPad → Main → Action → Distribution → Inverse → invNormCDf

$z_c = -1 \times$ invNormCDf("C", c, 1, 0)

Where c is the CI% as a decimal.

STATISTICAL INFERENCE EXAMPLES

1 Determine a 95% confidence interval of a sample of 25 results with mean of 20 and variance of 4.

$20 - 1.96\left(\frac{2}{\sqrt{25}}\right) \leq \mu \leq 20 + 1.96\left(\frac{2}{\sqrt{25}}\right)$

Hence, the 95% CI is $[19.216, 20.784]$

2 What size sample is needed to ensure that sample mean is within 1.5 of the population mean with 99% confidence, given the standard deviation is 13.

$n = \left(\frac{z \times \sigma}{d}\right)^2 = \left(\frac{2.58 \times 13}{1.5}\right)^2 = 499.96 \approx 500$

3 How large of a sample is needed to be 95% confident that the sample mean is within 10 of the population mean, given the standard deviation is 15.

$10 = 1.96\left(\frac{15}{\sqrt{n}}\right) \rightarrow n = 8.6436 \approx 9$

4 45 samples of mean 94 and standard deviation 12 was taken. Determine the parameters of the normal distribution.

$X \sim N\left(94, \left(\frac{12}{\sqrt{45}}\right)^2\right)$

YOUR NOTES AND EXAMPLES